ALARD PUBLIC SCHOOL
HOLIDAY HOMEWORK
CLASS 3

COMMON NOUNS AND PROPER NOUNS

NAME: _____ **CLASS:** _____

*Underline the **proper nouns** in the sentences below.*

1. Jane is my sister,

2. Deepavali is a joyous occasion.

3. My brother was born in Manila.

4. John is going overseas in May.

5. The boys enjoy eating Chinese food.

6. I enjoyed watching the movie "Rio".

7. I am a member of the English Society.

8. My friend bought a Samsung television.

9. We often do our shopping at Tesco Supermarket.

10. My mother works in Sri Tasik school.

Nouns

Directions: Click the nouns in the following sentences

1. The plane landed safely at the airport.
2. The boy dropped the soda on the table.
3. My dog likes to play with a ball and some toys.
4. I saw my friend at the mall.
5. There was a huge spider crawling across my bed.
6. Are those people waiting to get on the bus?
7. Friday is my favorite day of the week.
8. Children enjoy playing video games.
9. Nala, my pet, gave birth to eight cute puppies.
10. My birthday is in October.
11. John and Robert are twins.
12. In the Fall, leaves change color and the weather becomes cooler.

Revision worksheet: Nouns

1-

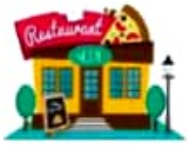

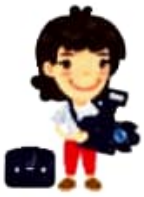

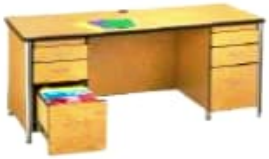

Match the picture with the correct category:

Name of a person	
Name of a thing	
Name of a place	

2- Choose the correct answer:

1. Name of a thing:
a. fizzy drink b. mom c. school d. man

2. Name of a person:
a. hospital b. photographer c. museum d. school

3. Name of a place:
a. dentist b. teacher c. Saudi Arabia d. girl

4. Name of a thing:
a. boy b. pasta c. museum d. Riyadh

5. Name of a person:
a. China b. Turkey c. librarian d. Spain

6. Name of a place:
a. Brazil b. sandwich c. water d. tea

6. Name of a place:
a. sister b. brother c. dad d. hospital

Nouns: What's Proper and What's Common?

Nouns are persons, places, things, and other things that people have, like ideas. Common nouns name an ordinary person, place, thing, or idea. Proper nouns name specific people, places, things, or ideas.

One noun in each of the following sentences has been underlined for you. Write "C" for common noun or "P" for proper noun in the space next to the sentence.

1. **Our school carnival is next week. _____**
2. **Lucy, my pet cat, is having kittens. _____**
3. **This summer I am going to China. _____**
4. **My backpack is heavy._____**
5. **Jim's bike is blue._____**
6. **The National Anthem is played before sports events. _____**
7. **Your perfume smells nice. _____**
8. **President Roosevelt gave speeches called Fireside Chats. _____**
9. **I lost my library book. _____**
10. **I have cookies baking in the oven._____**

एक और अनेक

बच्चों आओ 'ए' की मात्रा लगाकर एक चीज़ से अनेक चीज़ें बनाते हैं।

एक		अनेक
केला	⟷	केले
1. बेटा	⟷	_____
2. लड़का	⟷	_____
3. ताला	⟷	_____
4. तारा	⟷	_____
5. सारा	⟷	_____
6. हमारा	⟷	_____
7. मेरा	⟷	_____
8. जूता	⟷	_____
9. गमला	⟷	_____

संज्ञा की पहचान

नीचे दिए गए वाक्यों में से संज्ञा [नाम वाले] शब्दों को घेरा लगाएँ।

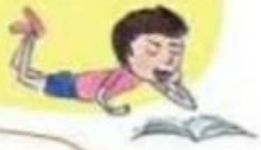

लता हलवा बना रही है।

1. मैं पाठशाला जा रहा हूँ।
2. मेरी कमीज़ नीली है।
3. शेर तेज़ दौड़ता है।
4. अजय पढ़ रहा है।
5. राजू जलेबी खा।
6. चिड़िया उड़ गई।

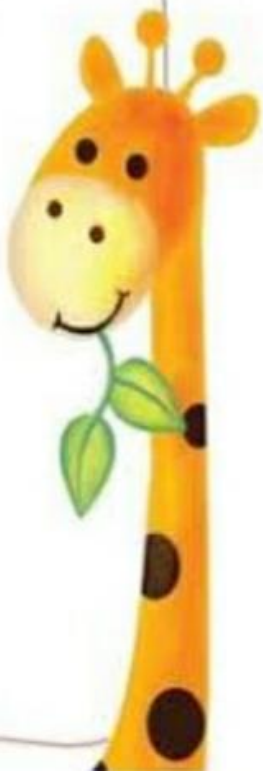

चित्र देखकर , सही "नाम वाले शब्द" चुनकर खाली जगह भरिए :

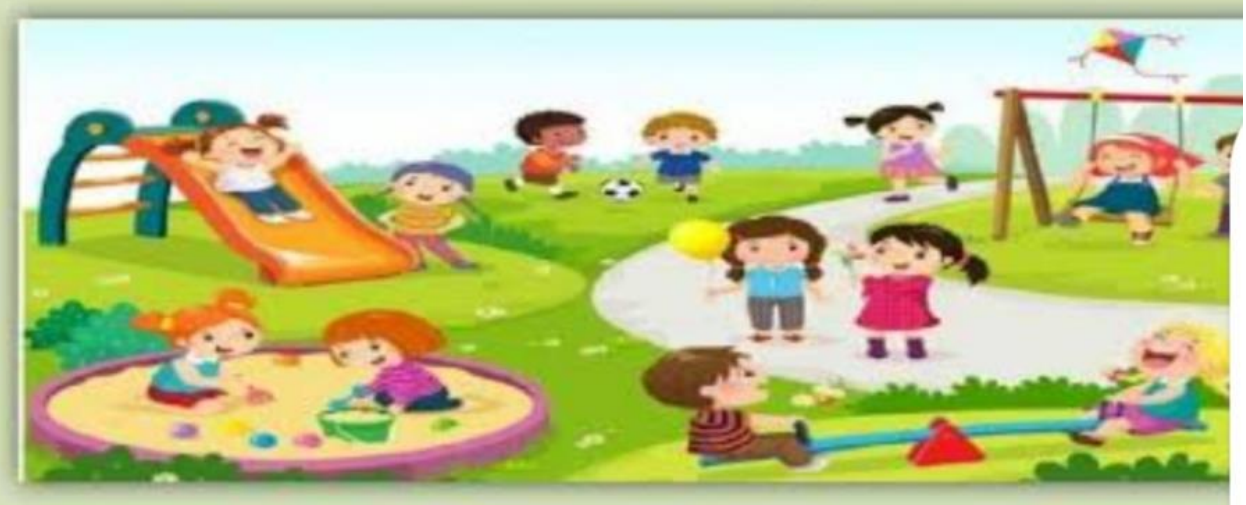

पतंग	गुब्बारा	लड़कियाँ
इंद्रधनुष	लड़के	रंग - बिरंगे

1) आसमान में सुंदर _____ दिखाई दे रहे हैं ।

2) एक लड़की _____ उड़ा रही है ।

3) दो _____ रेत से खेल रहे हैं और उनके पास _____ गेंद हैं

4) नीली कमीज़ पहनी लड़की के हाथ में पीला _____ है ।

5) दो _____ गेंद से खेल रहे हैं ।

Art and Craft Activity (2022-23)

Class III

Q.1.

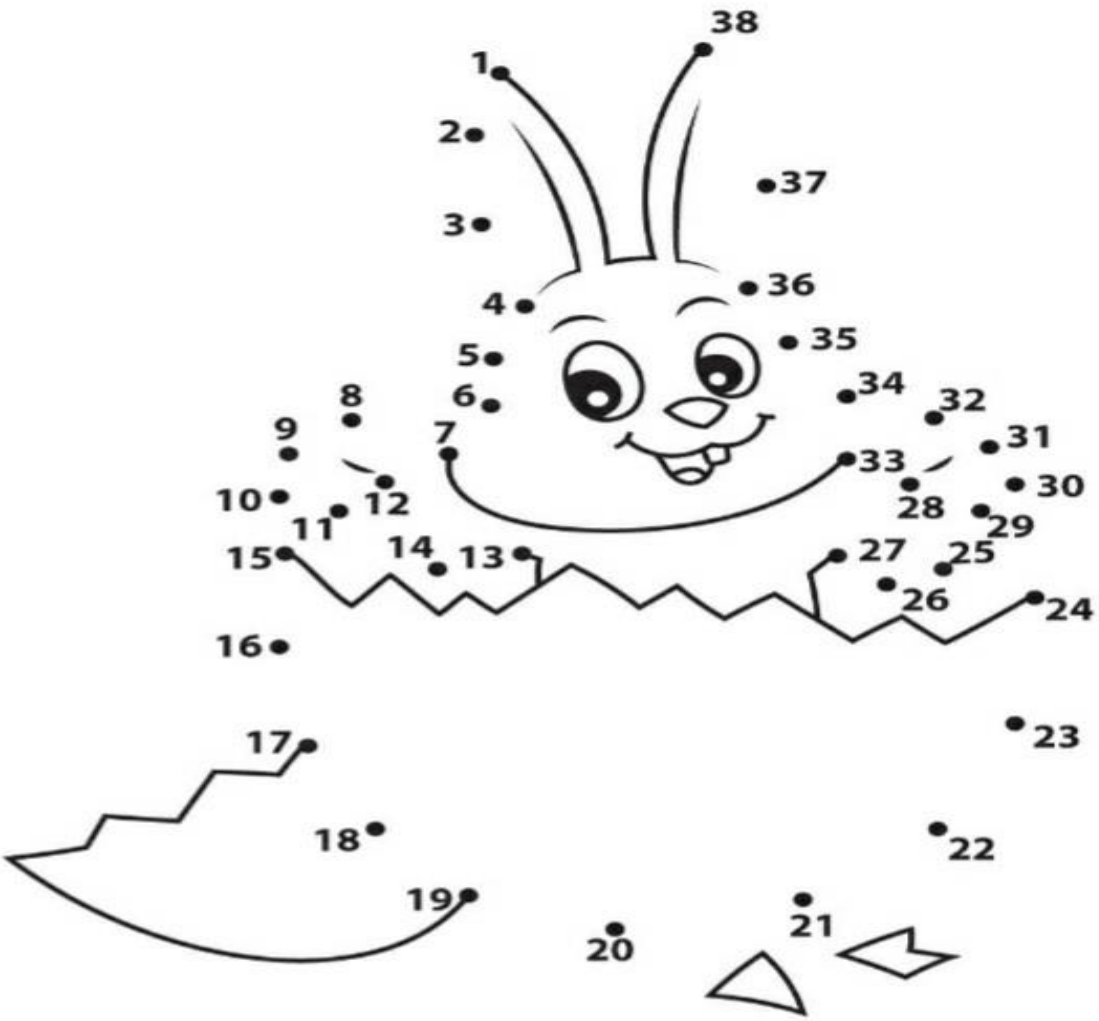

Join the numbers and complete the picture and colour it.

Q.2.Make a photo frame of your family.

(Note: Both the Questions are compulsory. Make a folder or file and hand it to class Teacher.)

holiday homework class 3

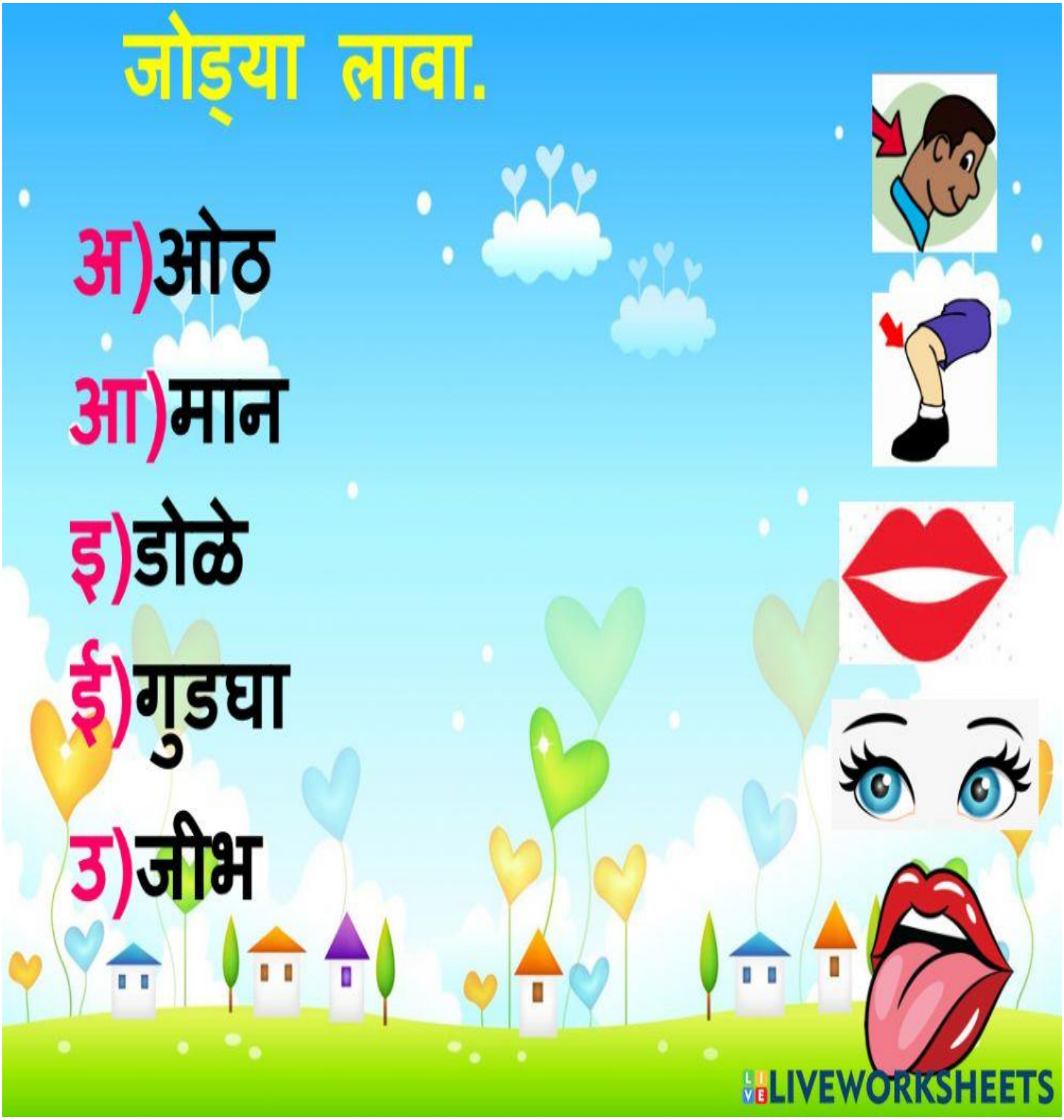

write the name of the flowers in marathi using initials

1 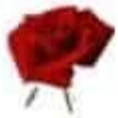 गु

2 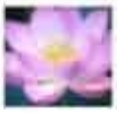 क

3 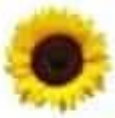 सू

4 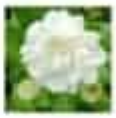 कुं

5 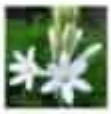 रज

6 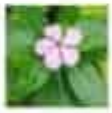 स

7 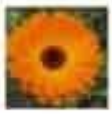 झे

8 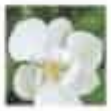 चं

9 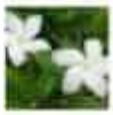 त

10 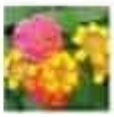 घ

G. K.

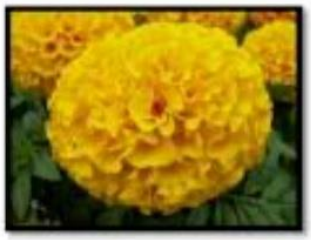

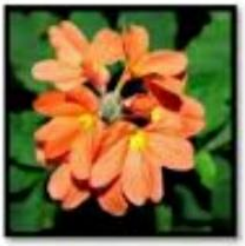

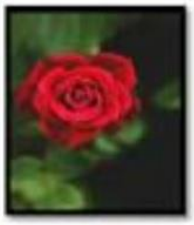

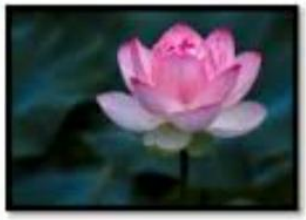

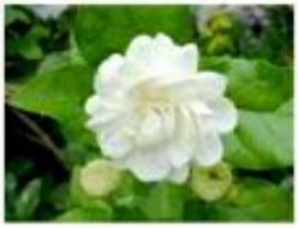

Identify picture and write its name:

science Identify the

Parts of a Plant

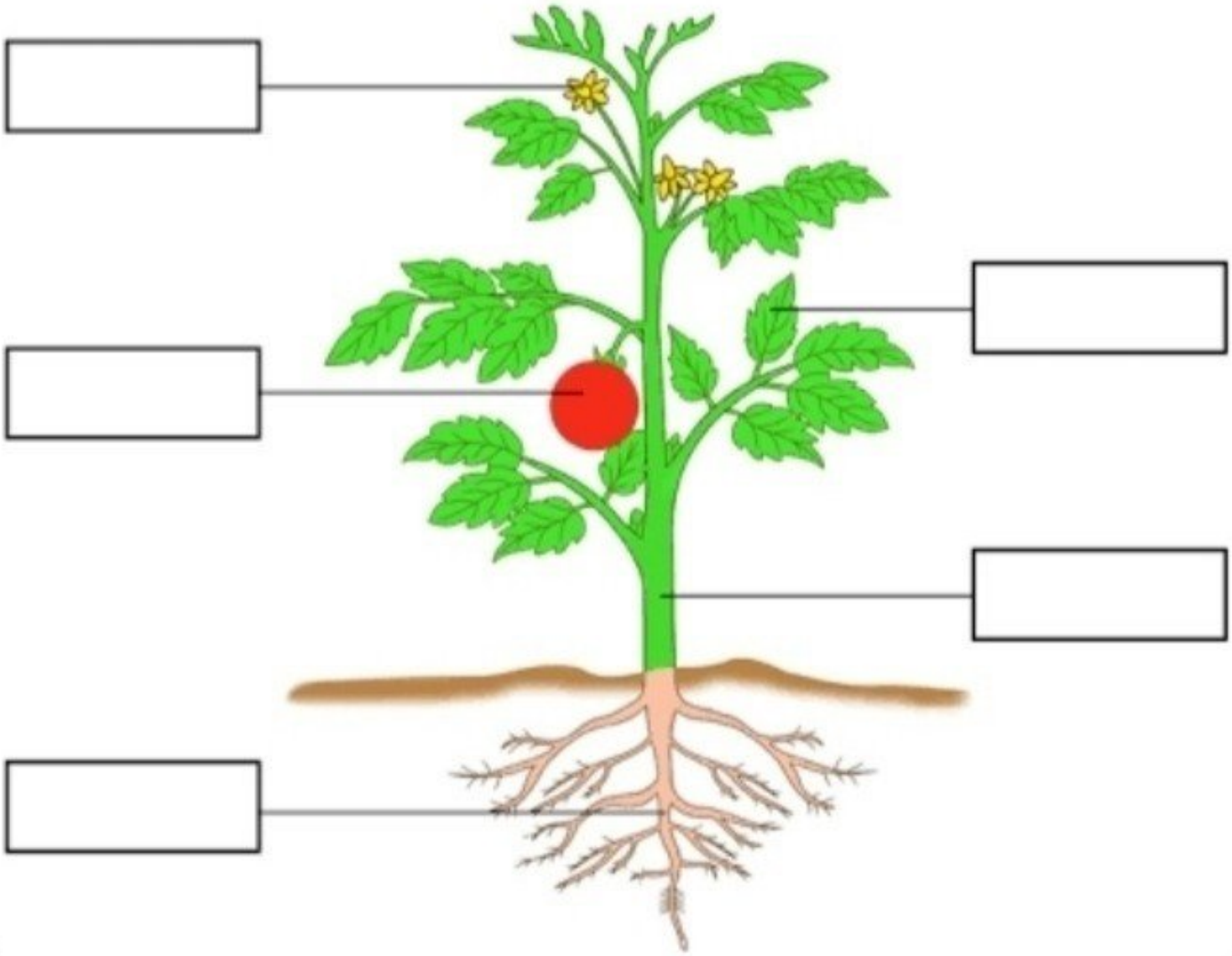

Cut out the labels, and paste them in place

Flower | Fruit | Stem | Leaf | Root

NATURAL SCIENE - UNIT 4 – LIVING THINGS

1.

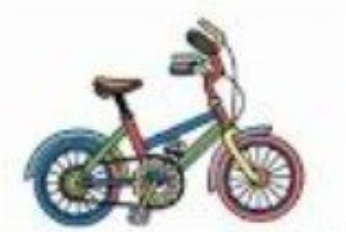

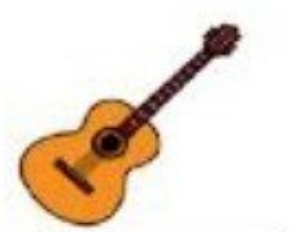

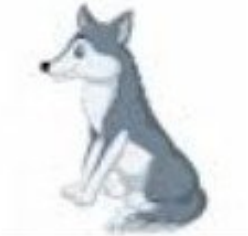

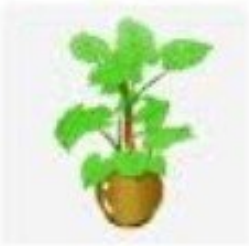

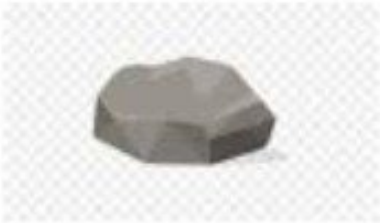

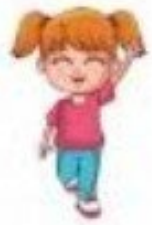

Write "Living thing" or "Non-living thing" under the following pictures:

2.

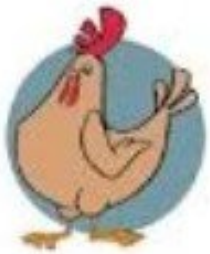

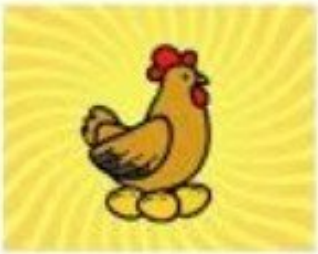

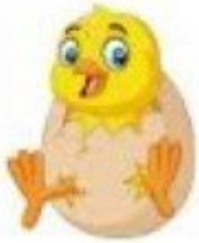

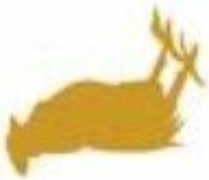

Write the following words under the correct picture:

Reproduce	Grow	Born	Die

3. Write viviparous or oviparous:

- Horses and cows are _____
- Crocodiles and turtles are _____
- Snakes and ducks are _____
- Humans and dogs are _____

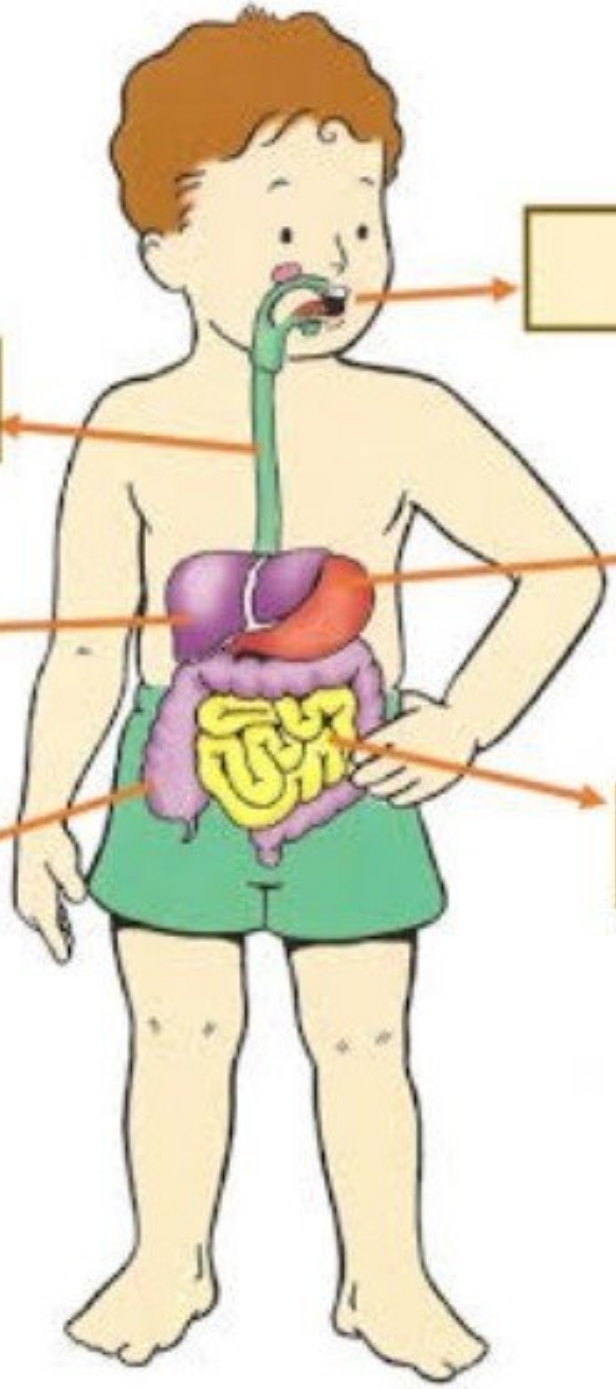

Mouth

Esophagus

Stomach

Liver

Large intestine

Small intestine

These organs make up the Digestive System

Tens and Ones

Write down how many **tens** and **ones** are in each number.

45	_____ tens _____ ones	34	_____ tens _____ ones
52	_____ tens _____ ones	46	_____ tens _____ ones
25	_____ tens _____ ones	68	_____ tens _____ ones
35	_____ tens _____ ones	90	_____ tens _____ ones
45	_____ tens _____ ones	51	_____ tens _____ ones
68	_____ tens _____ ones	62	_____ tens _____ ones

© Copyright 2017 BeeOne Media Pvt. Ltd. All Rights Reserved.

Handling Data

A zoologist was studying about animals and their habitat. Here is what he noted.

Desert	Artic	Grasslands
21	9	39

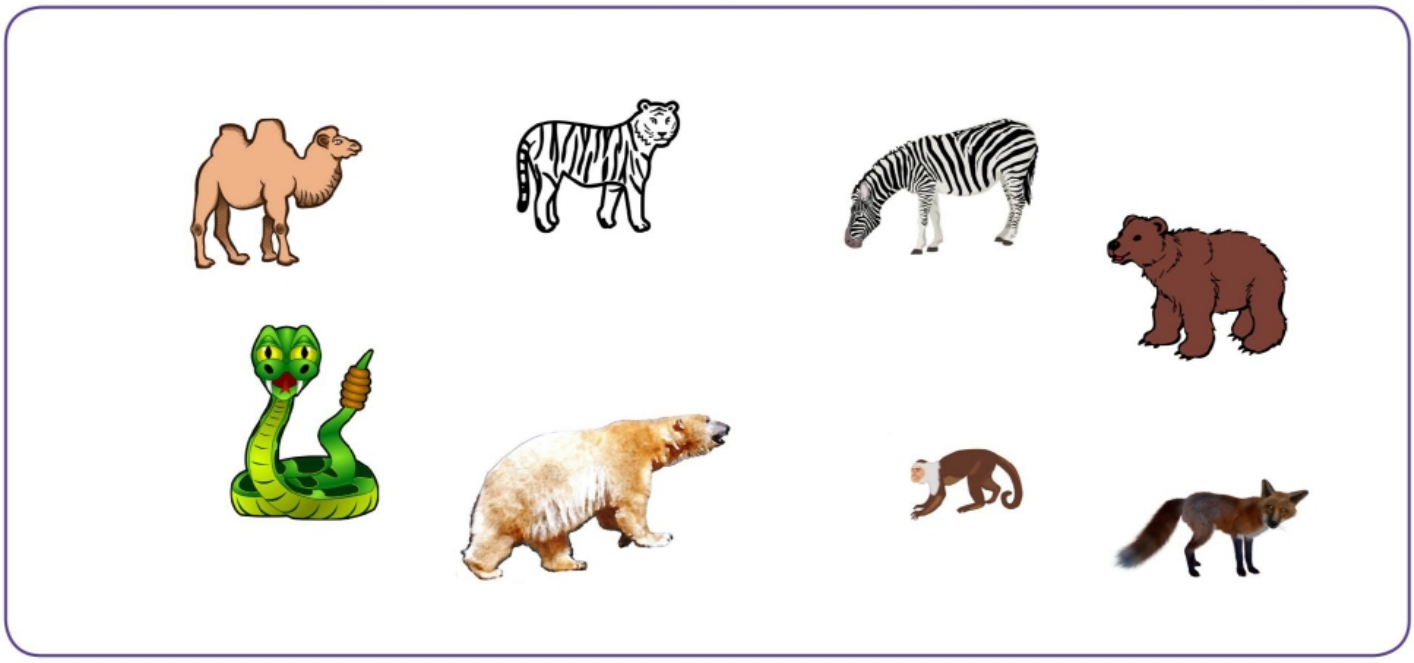

Record this in the graph below:

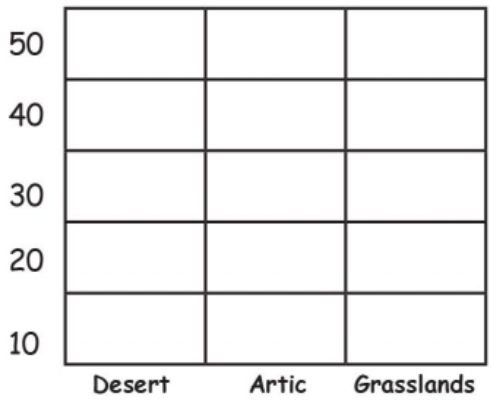

Answer these questions:

1. How many animals were studied by the zoologist? _____

2. Which animal was studied the most? _____

3. Which animal was studied the least? _____

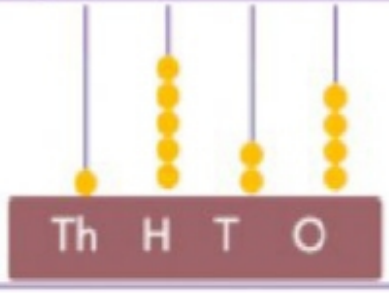

Count on abacus.

1524

1

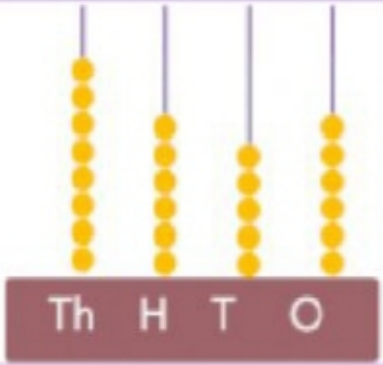

2

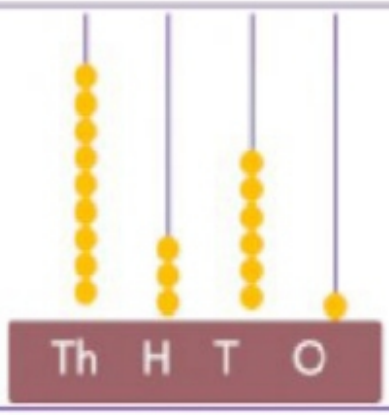

3

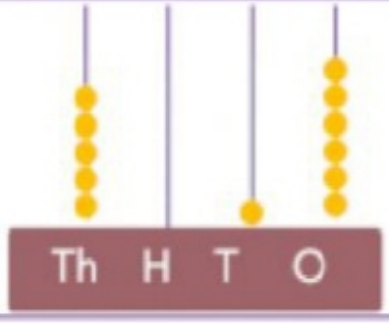

Direction: Match the picture with their functions .

Find the name of given devices.

Monitor Hard disk Mouse RAM CPU Microphone Compact Disk Pen drive Printer

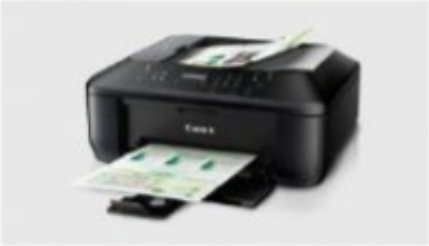

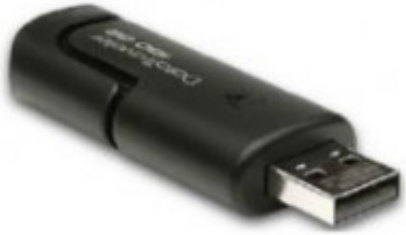

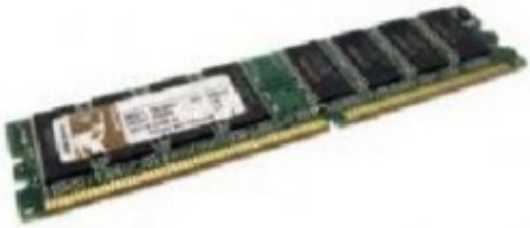

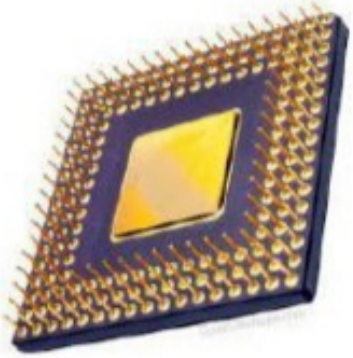

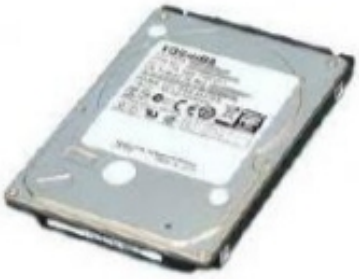

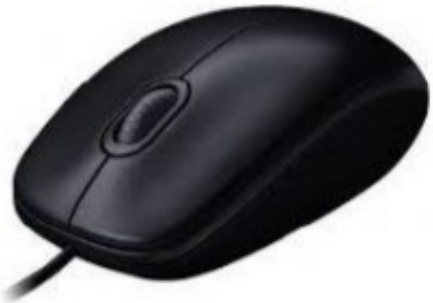

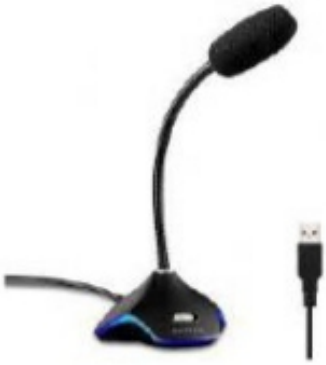

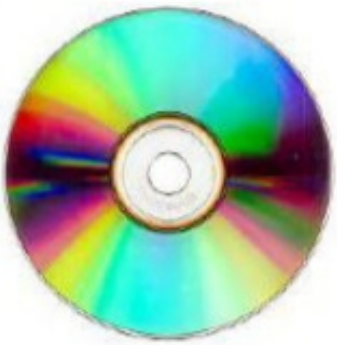

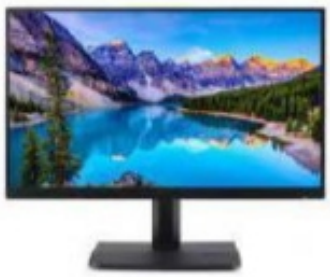

Type the names of the computer parts in the spaces under the picture

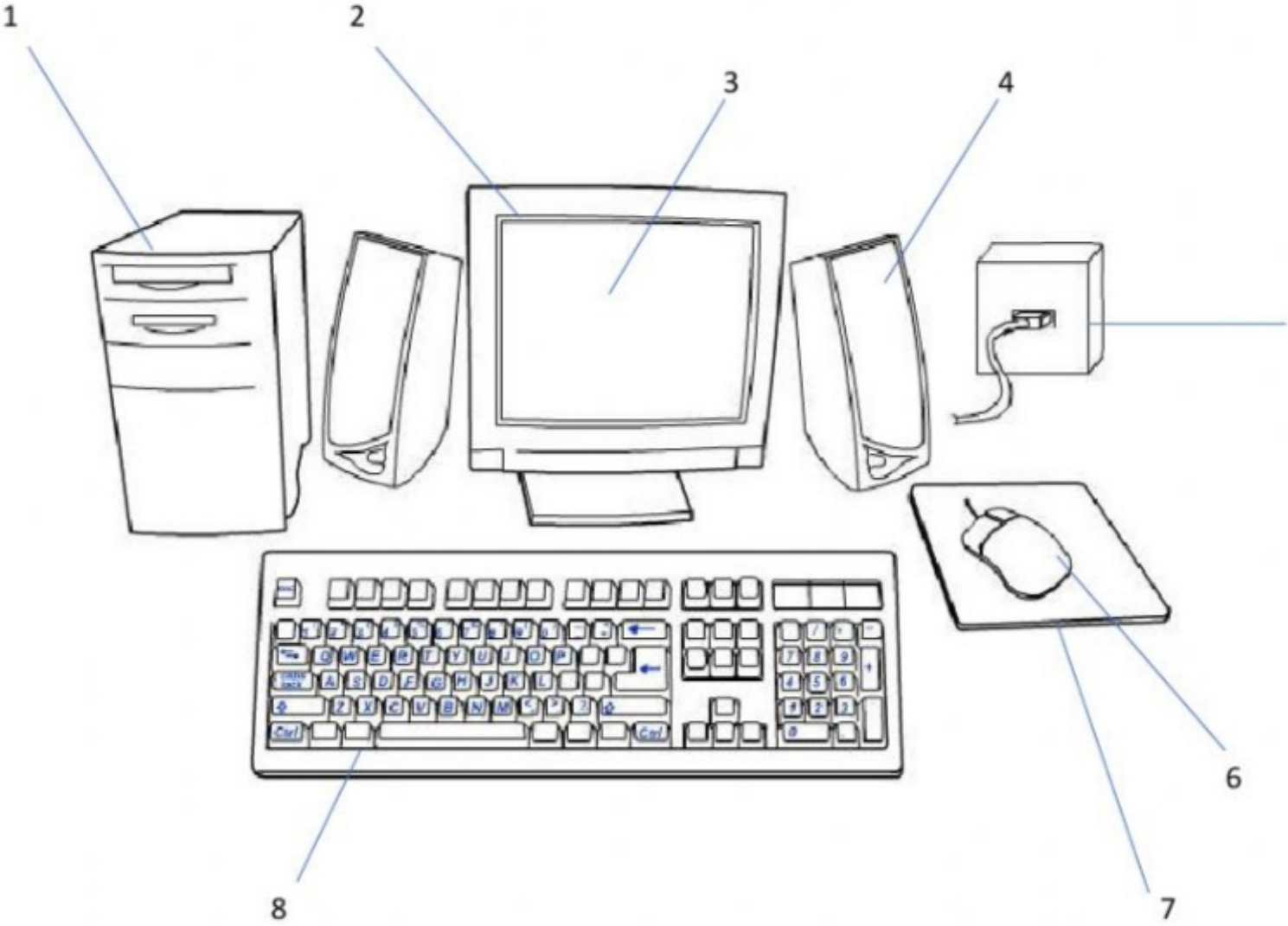

1. _____
2. _____
3. _____
4. _____
5. _____
6. _____
7. _____
8. _____

S. St.

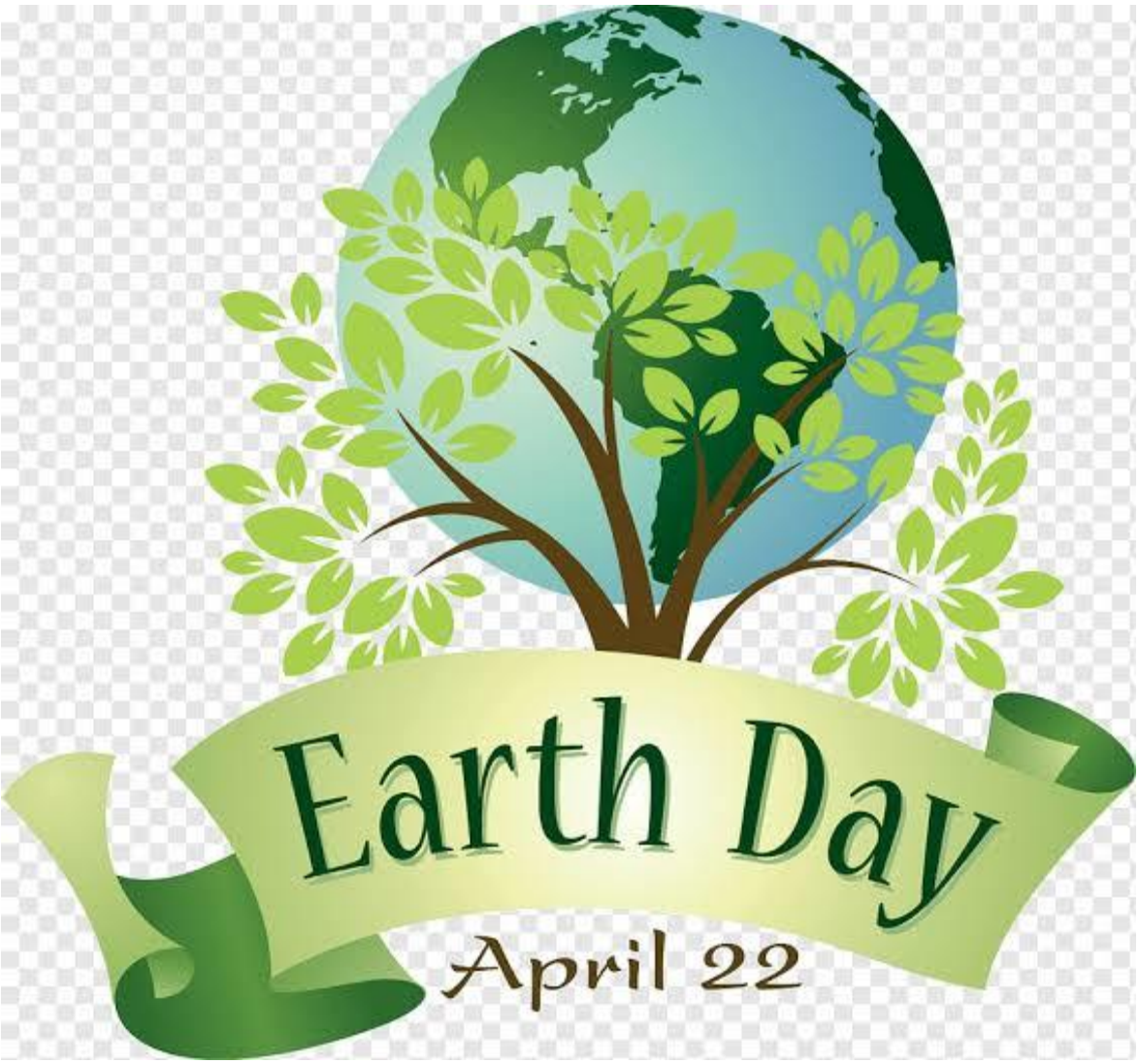

We celebrated Earths day on 22 April Make a beautiful poster on save mother Earth and write 3/5 lines on it

This assignment carries 5% weightage of annual assessment of 2022-2023.